How ManY?

1. Count the items
2. Write the numbers.
3. Add the numbers.
4. Match to the job.

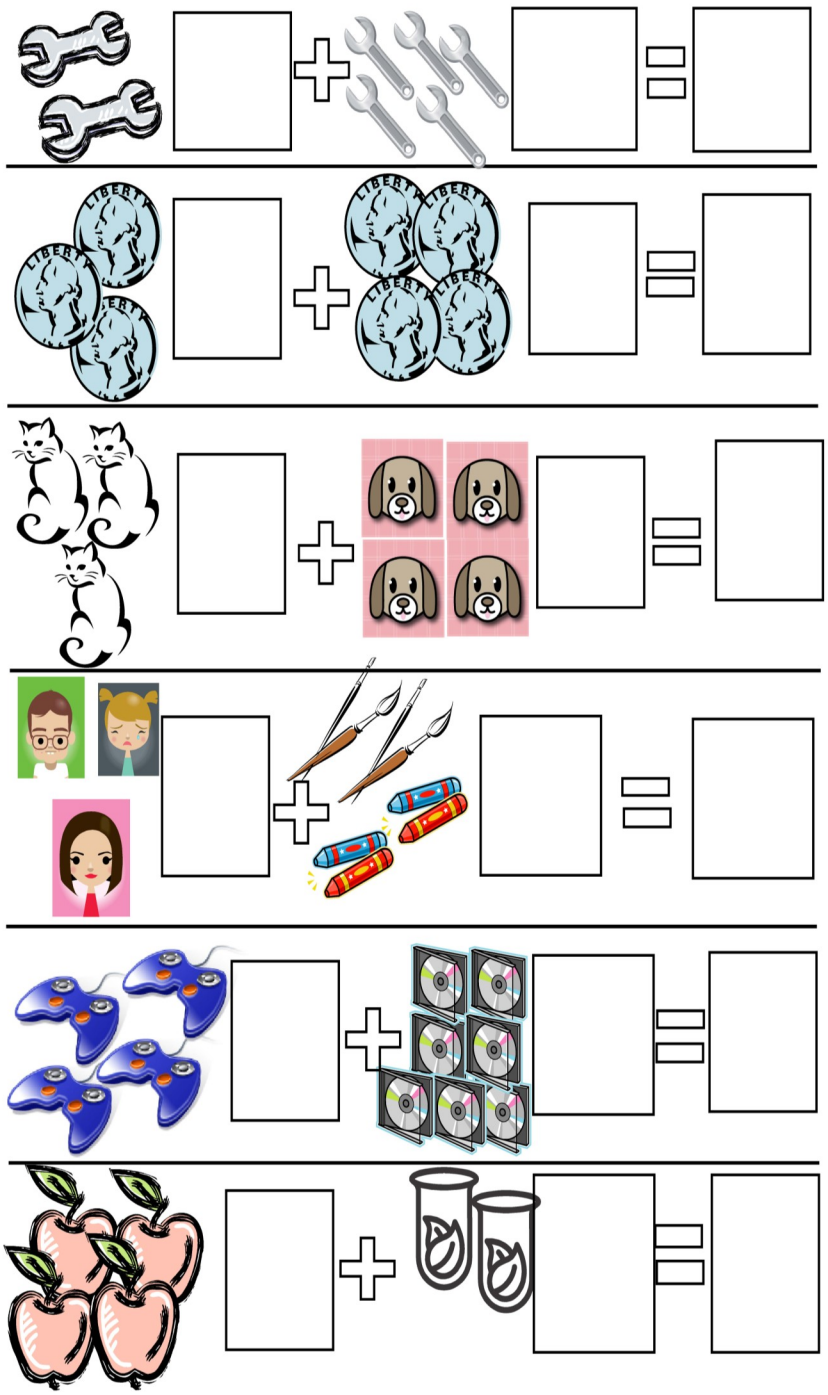

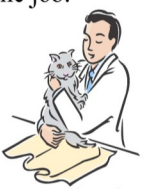

Veterinary Technologist

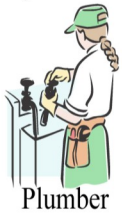

Plumber

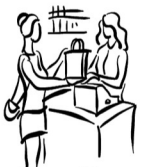

Store Owner

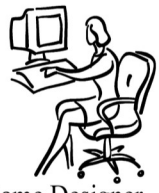

Video Game Designer

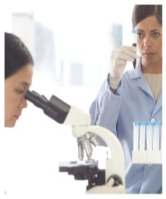

Food Scientist

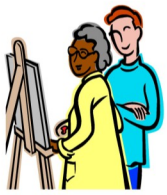

Art Therapist

SOLs ADDRESSED IN THIS ACTIVITY: **Kindergarten-Math** K.2, K.6; **1st Grade-Math** 1.1, 1.4, 1.8, 1.9; **2nd Grade-Math** 2.6; **Career Development K-3:** EC1